Northern and Southern Resources, 1861

Military Strength

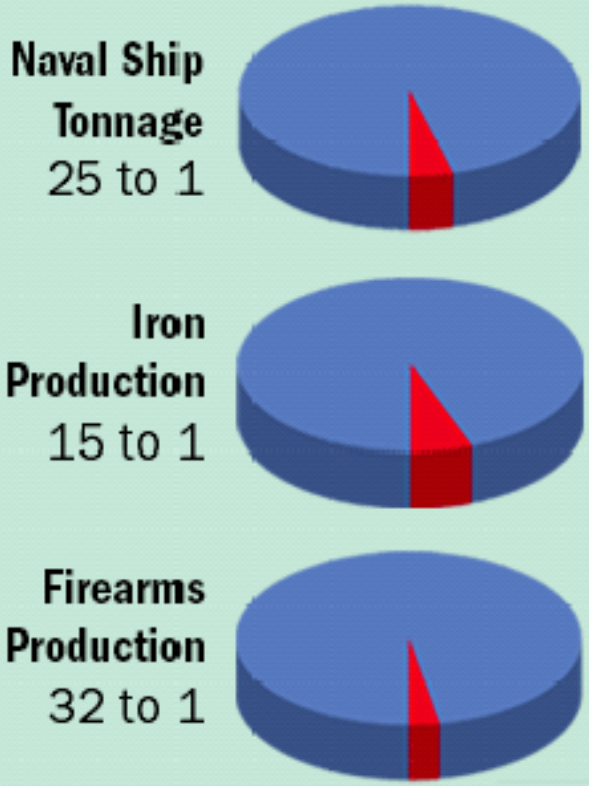

Source: *Times Atlas of World History*, 1989

Population

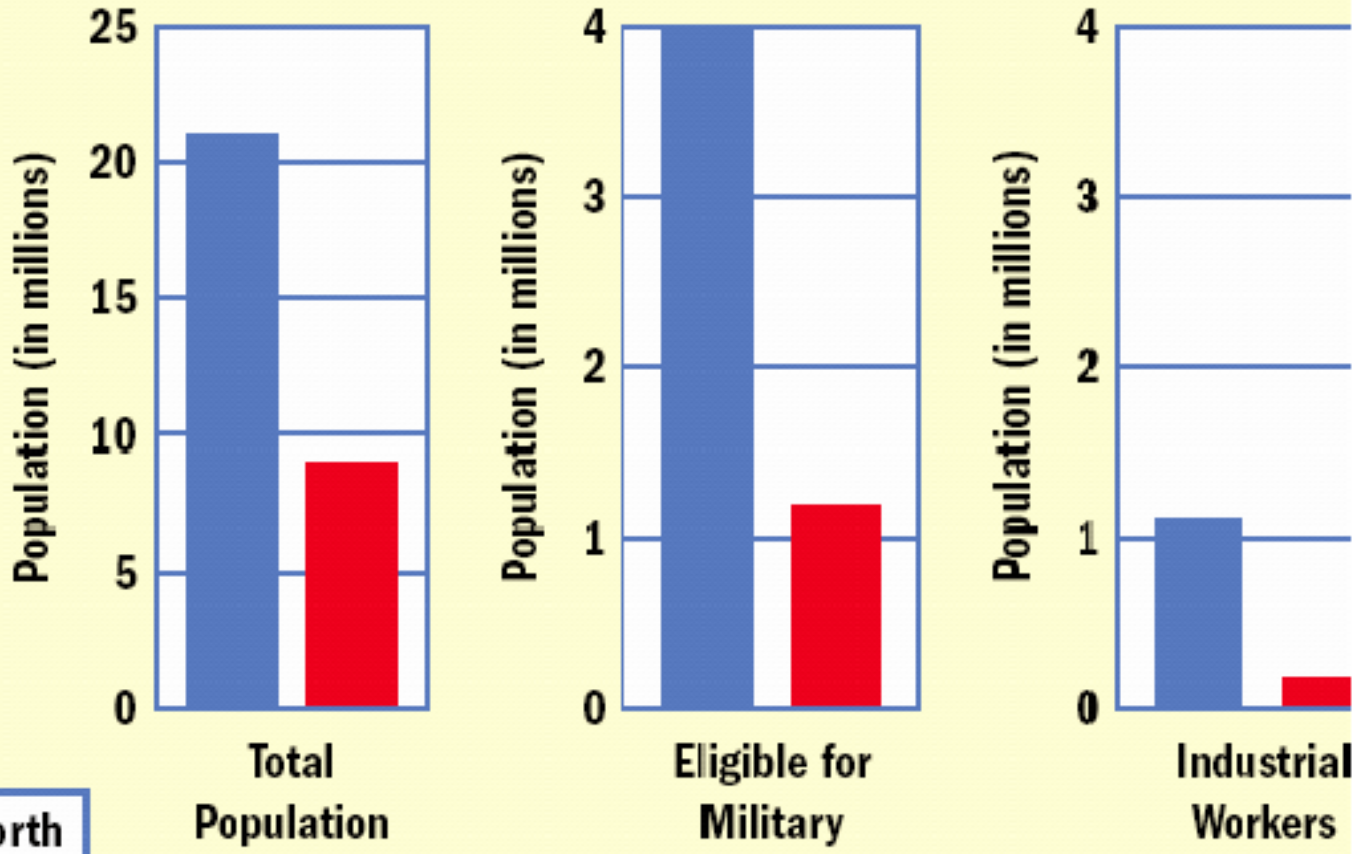

Source: *Battles and Leaders of the Civil War* (1884–1888; reprinted ed., 19

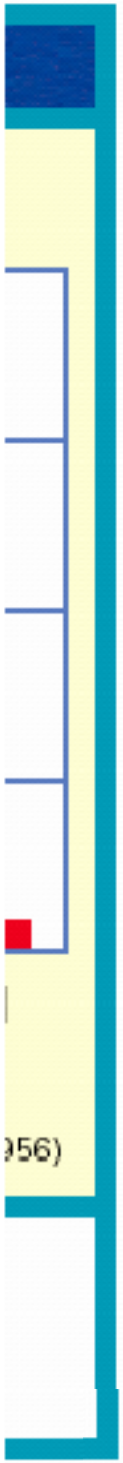

SKILLBUILDER **Interpreting Graphs**

1. Which side—North or South—had the advantage in terms of industrial production?
2. What do the overall data suggest about the eventual outcome of the war?